COMPETENCE BASED CURRICULUM HOMEWORK ENGAGEMENT PROGRAM GRADE 2 2024 AUGUST MATHEMATICS

1. **NUMBERS**

   What is 19 written in words?

2. A farmer had eighty four cows in her sheds. How many cows are these in symbols?

3.

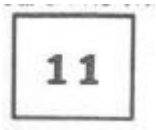

Jomo made a card like the one shown below.

   Write the number on the card in words.

4. Write thirty nine in symbols.

5. Write the missing number in the number pattern below, 76, 72,

   68, 64, _____, 56

6.

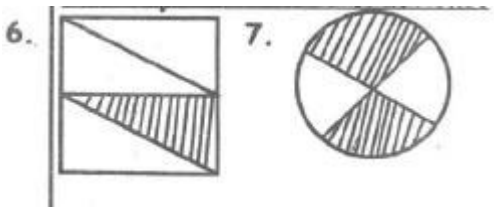

Identify the shaded fractions.

7. A class had 35 learners. A teacher called 23 of them. How many remained in class?

8. Fill in the blank space.

+	12
13	25
13	38
31	

9. Our class has 27 pupils. Write the place value of digit 2 in this number.

10. **MEASUREMENT**

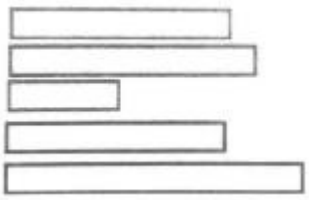

Colour the ones with the same length.

11.

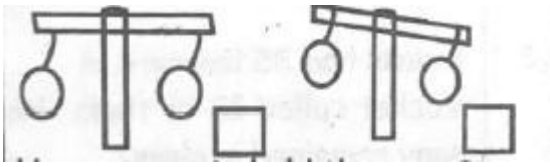

Below are tables in the head teachers office. Tick the shorter table.

12. Colour the heavier one.
13.

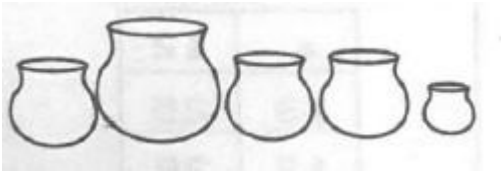

Tick the one with the same mass.

14.

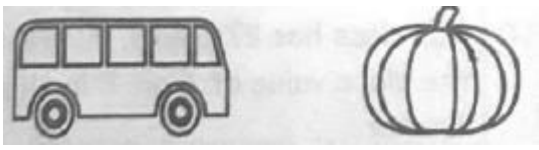

How many pots hold the same?

15. Colour a need red and a want yellow.

16. We should take our breakfast in the _____.

    (evening, morning, afternoon)

17. The month just before July is called, _____

    (August, June, September)

18. I take my lunch in the _____

    (morning, evening, afternoon)

19. The type of line used to draw a circle is called a _____.

    (straight, curved, wavy)

20. Draw the following shapes. a).

    Triangle

    b). Rectangle

    c). Circle.

21. Re-draw the pattern below.

Answers

1. nineteen
2. 84
3. eleven
4. 39
5. 60
6. Answer to be assessed by the teacher.
7. 12
8. 69
9. tens
10. Answer to be assessed by the teacher.

11. Answer to be assessed by the teacher.

12. Answer to be assessed by the teacher.

13. Answer to be assessed by the teacher.

14. 3

15. Answer to be assessed by the teacher.

16. morning

17. june

18. afternoon

19. curved

20. Answer to be assessed by the teacher.

21. Answer to be assessed by the teacher.