COMPETENCE BASED CURRICULUM HOMEWORK ENGAGEMENT PROGRAM GRADE 6 2024 AUGUST SCIENCE AND TECHNOLOGY

1.

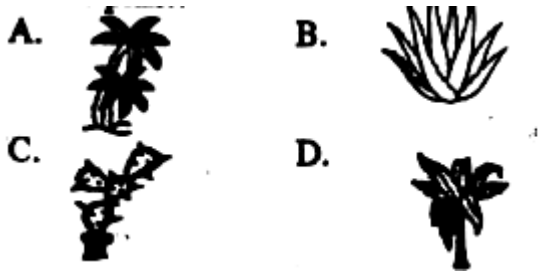

Which one of the following shows a cactus plant?

   A. A
   B. B
   C. C
   D. D

2. Some Grade six learners were asked to name the part of a plant used for absorption of water and mineral salts:

   Kamene: Branch

   Ngugi: Leaves

   Wayua: Stem

   Hassan: Roots

   Who among them was correct?

   A. Kamene
   B. Ngugi
   C. Hassan
   D. Wayua

3. Which among the following plants has a different root system?

   A. Carrot
   B. Sugarcane
   C. Groundnuts
   D. Pea

4. The following are characteristics of a certain small animal:

   (i) Three body parts.

   (ii) Three pairs of legs.

(iii) Presence of compound eyes.

(iv) No backbone.

Which of the following small animal has been described above?

A. Scorpion
B. Butterfly
C. Centipede
D. Spider

5.

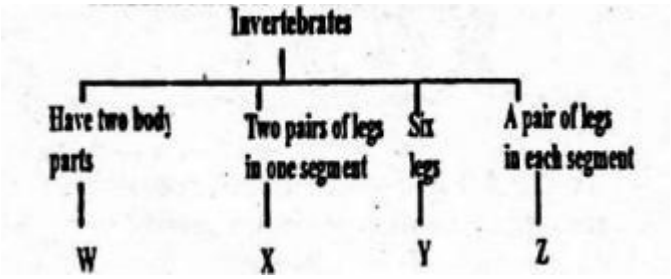

The chart below shows a part of the classification of invertebrates.

In which category is a mite likely to fall?

A. X
B. Z
C. Y
D. W

6.

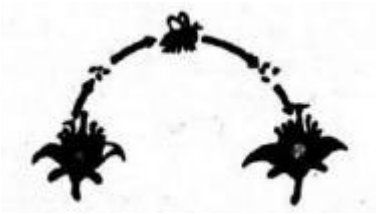

The illustration below shows an importance of invertebrates to man.

The illustration above shows the importance of invertebrates in

A. nectar collection
B. feeding
C. pollination
D. decoration

7.

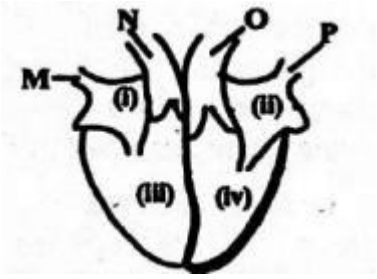

<u>Use the diagram below to answer the following questions.</u>

The chamber marked **iii** is connected to the vessel marked

A. O
B. M
C. P

D. N

8. Which of the labelled parts shows the right auricle?

   A. iv
   B. i
   C. ii
   D. iii

9. The vessel marked **O**

   A. is the main artery
   B. carries deoxygenated blood to the lungs
   C. carries oxygenated blood to the heart for pumping
   D. is the main vein

10. Blood plasma transports all the following but not

    A. digested food
    B. waste materials
    C. hormones
    D. haemoglobin

11. In computing, the part of a computer used for display can also be used

    A. for processing data
    B. to edit a document
    C. to print a document
    D. for typing

12.

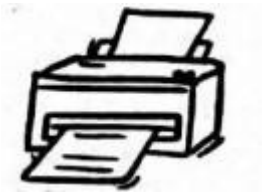

Amanda drew a device like the one shown below.

    What is the function of the computing gadget Amanda drew?

    A. Saving typed documents
    B. Printing documents
    C. Retrieving lost documents
    D. Downloading files

13. When creating a Word document, what is the use of a cursor?

    A. Correcting spelling errors
    B. Showing the beginning of a text
    C. Creating spaces between words in a text
    D. Showing the end of a text

14. A space bar is found on the

    A. mouse
    B. keyboard
    C. CPU
    D. monitor

15. When handling computing devices, our hands should be

A. dry
B. smooth
C. wet
D. visible

Answers

1. C
2. Hassan
3. Sugarcane
4. Butterfly
5. W
6. pollination
7. N
8. i
9. is the main artery
10. haemoglobin
11. to edit a document
12. Printing documents
13. Showing the end of a text
14. keyboard
15. dry